Name: _____ Date: _____

Hi! I'm Marvin the Mouse and I just LOVE cheese!

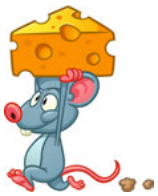

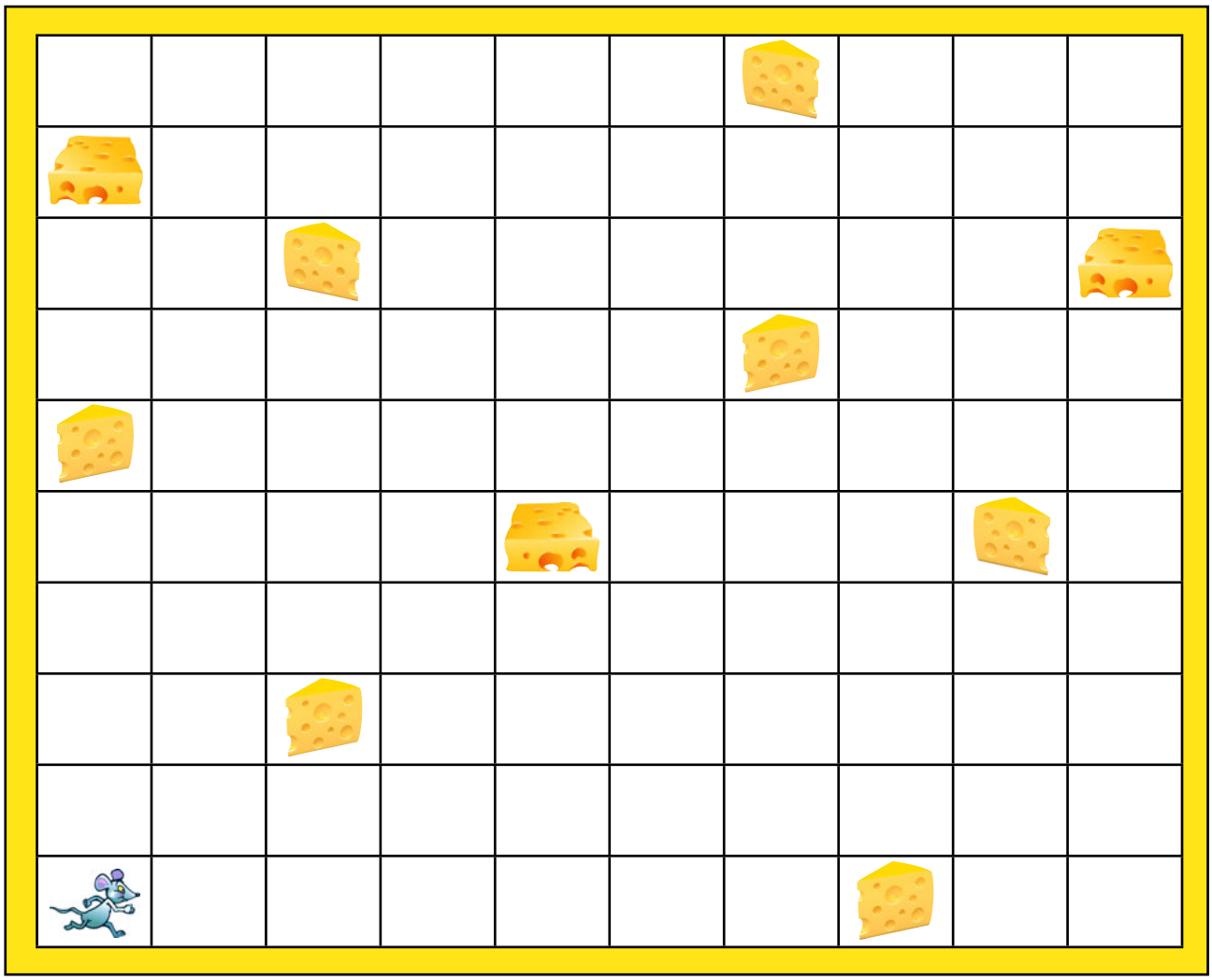

Using the directions North, South, East and West, can you describe the route I should take to collect all the cheese in this grid?

Directions:

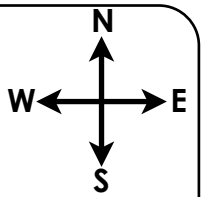

Copyright © PlanBee Resources Ltd 2016

Name: _____ Date: _____

Hi! I'm Marvin the Mouse and I just LOVE cheese!

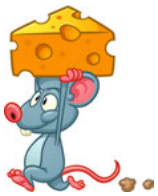

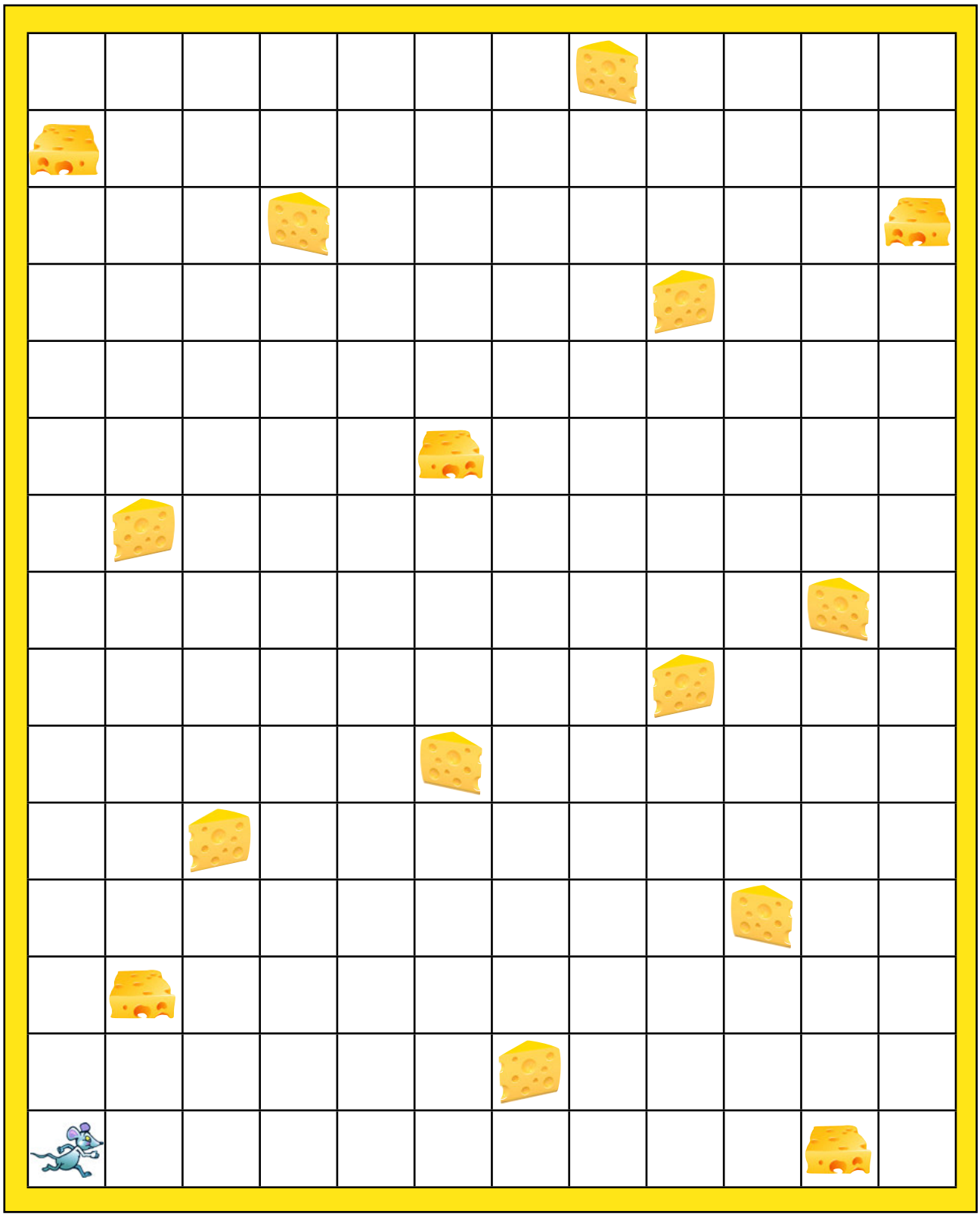

Using the directions North, South, East and West, can you describe two different routes I could take to collect all the cheese in this grid?

Copyright © PlanBee Resources Ltd 2016

Name: _____ Date: _____

Route 1:

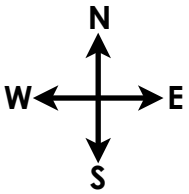

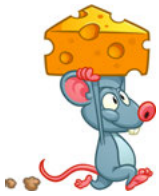

Route 2:

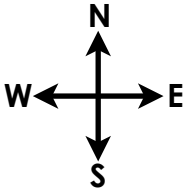

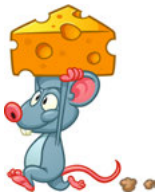

Copyright © PlanBee Resources Ltd 2016

Name: _____ Date: _____

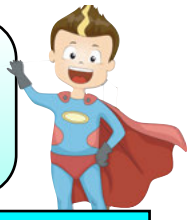

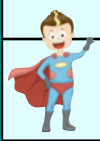

Hi! I'm Lighting Man and I am a superhero! I get my abilities from lightning bolts. Can you draw 20 lightning bolts in the grid below and describe my journey to collect them all? When you have finished, test a friend and see if they can place all the lightning bolts in the correct place from your route description.

Copyright © PlanBee Resources Ltd 2016

Name: _____ Date: _____

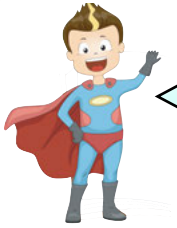

Describe my journey to collect all the lightning bolts clearly using the directions North, South, East and West. Can a friend follow the instructions to draw all the lightning bolts in the right place?

Copyright © PlanBee Resources Ltd 2016

Name: _____ Date: _____

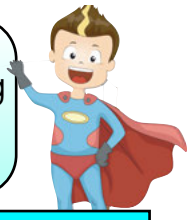

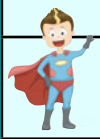

Can you follow your friend's instructions and put all 20 lightning bolts in the correct place?

Copyright © PlanBee Resources Ltd 2016

Name: _____ Date: _____

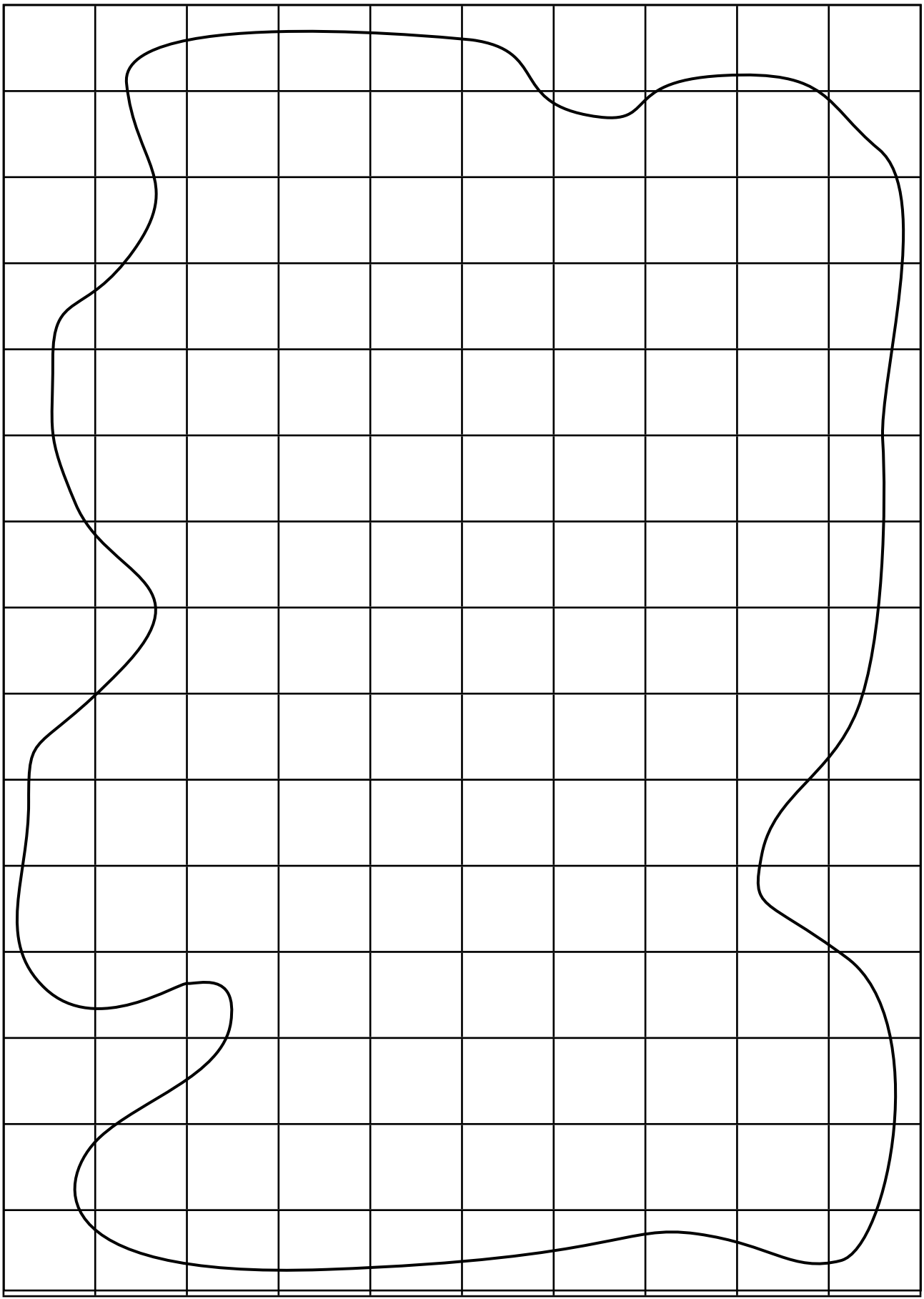

Copyright © PlanBee Resources Ltd 2016